Downloaded from Stanmorephysics.com

basic education

Department:
Basic Education
REPUBLIC OF SOUTH AFRICA

SENIOR CERTIFICATE/
NATIONAL SENIOR CERTIFICATE

GRADE 12

PHYSICAL SCIENCES: CHEMISTRY (P2)

NOVEMBER 2020

MARKS: 150

TIME: 3 hours

This question paper consists of 15 pages and 4 data sheets.

Copyright reserved

KWAZULU-NATAL

Downloaded from Stanmorephysics.com

INSTRUCTIONS AND INFORMATION

1. Write your examination number and centre number in the appropriate spaces on the ANSWER BOOK.
2. This question paper consists of TEN questions. Answer ALL the questions in the ANSWER BOOK.
3. Start EACH question on a NEW page in the ANSWER BOOK.
4. Number the answers correctly according to the numbering system used in this question paper.
5. Leave ONE line between two subquestions, e.g. between QUESTION 2.1 and QUESTION 2.2.
6. You may use a non-programmable calculator.
7. You may use appropriate mathematical instruments.
8. Show ALL formulae and substitutions in ALL calculations.
9. Round off your FINAL numerical answers to a minimum of TWO decimal places.
10. Give brief motivations, discussions, etc. where required.
11. You are advised to use the attached DATA SHEETS.
12. Write neatly and legibly.

Downloaded from Stanmorephysics.com

QUESTION 1: MULTIPLE-CHOICE QUESTIONS

Various options are provided as possible answers to the following questions. Choose the answer and write only the letter (A–D) next to the question numbers (1.1 to 1.10) in the ANSWER BOOK, e.g. 1.11 E.

1.1 Which ONE of the following is the general formula for the alkanes?

A C_nH_{2n}

B C_nH_{2n-2}

C C_nH_{2n+2}

D $C_nH_{2n+2}O$ (2)

1.2 The EMPIRICAL FORMULA of hexanoic acid is …

A $C_3H_6O_2$

B $C_6H_6O_2$

C $C_6H_{12}O_2$

D C_3H_6O (2)

1.3 Which ONE of the following is the CORRECT structural formula for METHYL ETHANOATE?

A	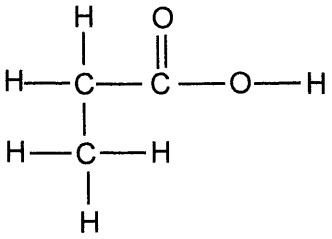	**B**	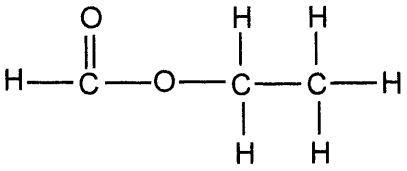
C	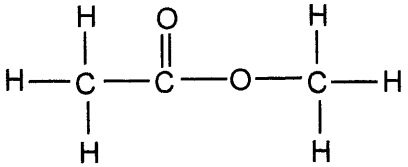	**D**	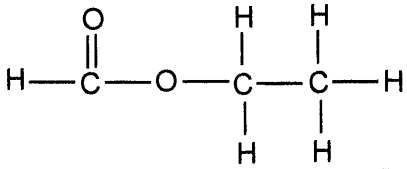

(2)

KWAZULU-NATAL

Downloaded from Stanmorephysics.com

1.4 Zinc (Zn) granules react as follows with EXCESS hydrochloric acid solution, $HC\ell(aq)$:

$$Zn(s) + HC\ell(aq) \rightarrow ZnC\ell_2(aq) + H_2(g)$$

Which ONE of the following combinations of volume and concentration of $HC\ell(aq)$ will result in the highest INITIAL reaction rate for the same mass of zinc granules used? (Assume that the zinc granules are completely covered by the acid in all cases.)

	VOLUME $HC\ell(aq)$ (cm^3)	CONCENTRATION $HC\ell(aq)$ ($mol\cdot dm^{-3}$)
A	50	0,5
B	100	1,0
C	200	0,1
D	200	0,5

(2)

1.5 The role of a catalyst in a chemical reaction is to increase the ...

A yield.

B activation energy.

C heat of reaction.

D rate of the reaction. (2)

1.6 Consider the equilibrium represented by the balanced equation below:

$$2CrO_4^{2-}(aq) + 2H^+(aq) \rightleftharpoons Cr_2O_7^{2-}(aq) + H_2O(\ell) \quad \Delta H < 0$$

Which ONE of the following changes to the equilibrium will favour the forward reaction?

	TEMPERATURE	pH
A	Decrease	Increase
B	Decrease	Decrease
C	Increase	Increase
D	Increase	Decrease

(2)

1.7 The conjugate base of HPO_4^{2-} is ...

A OH^-

B PO_4^{3-}

C $H_2PO_4^-$

D H_3PO_4 (2)

Downloaded from Stanmorephysics.com

1.8 Which ONE of the following reactions will proceed spontaneously under standard conditions?

A $Ni^{2+}(aq) + H_2(g) \rightarrow Ni(s) + 2H^+(aq)$

B $Br_2(\ell) + 2C\ell^-(aq) \rightarrow 2Br^-(aq) + C\ell_2(g)$

C $2Fe^{3+}(aq) + 2I^-(aq) \rightarrow 2Fe^{2+}(aq) + I_2(s)$

D $2Cu^+(aq) + Pb^{2+}(aq) \rightarrow 2Cu^{2+}(aq) + Pb(s)$ (2)

1.

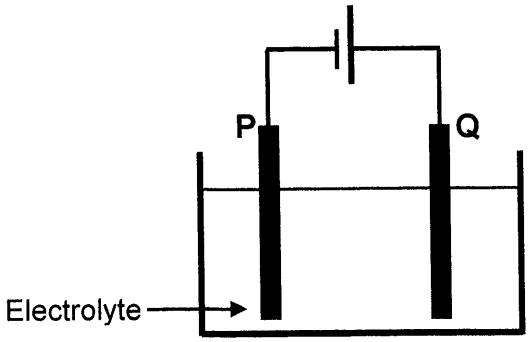

9 The simplified diagram below represents an electrochemical cell used for the PURIFICATION of copper.

Which ONE of the graphs below represents the CHANGE IN MASS of electrodes **P** and **Q** during the purification process?

A
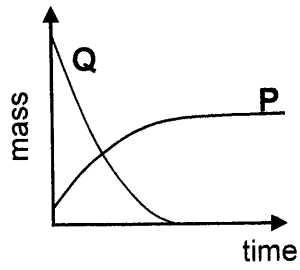

B
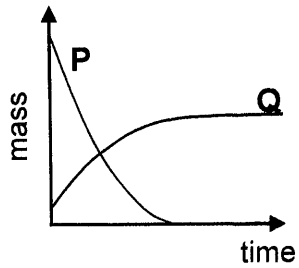

C
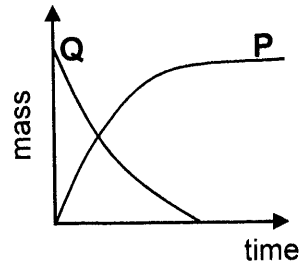

D
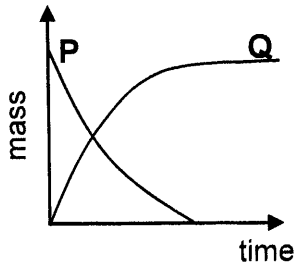

(2)

1.10 Eutrophication in water is caused by …

A algal bloom.

B bacterial nitrogen fixation.

C an increase in plant nutrients.

D a depletion of oxygen concentration. (2)

[20]

Downloaded from Stanmorephysics.com

QUESTION 2 (Start on a new page.)

The letters **A** to **E** in the table below represent five organic compounds.

A	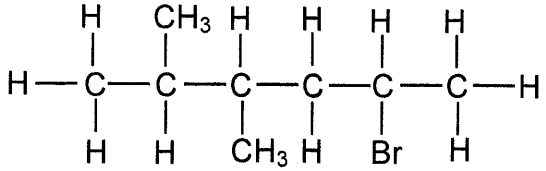	**B**	C_3H_8O
C	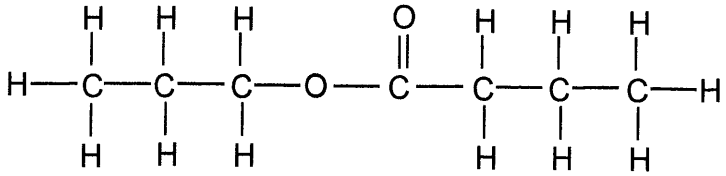	**D**	Pentan-2-one
E	4-methylpent-2-yne		

Use the information in the table to answer the questions that follow.

2.1 For compound **D**, write down the:

2.1.1 Homologous series to which it belongs (1)

2.1.2 IUPAC name of a FUNCTIONAL ISOMER (2)

2.2 Write down the:

2.2.1 IUPAC name of compound **A** (3)

2.2.2 STRUCTURAL FORMULA of compound **E** (2)

2.3 Compound **B** is a primary alcohol.

2.3.1 Write down the meaning of the term *primary alcohol.* (2)

Compound **B** reacts with another organic compound **X** to form compound **C**.

Write down the:

2.3.2 Type of reaction that takes place (1)

2.3.3 IUPAC name of compound **X** (1)

[12]

Downloaded from Stanmorephysics.com

QUESTION 3 (Start on a new page.)

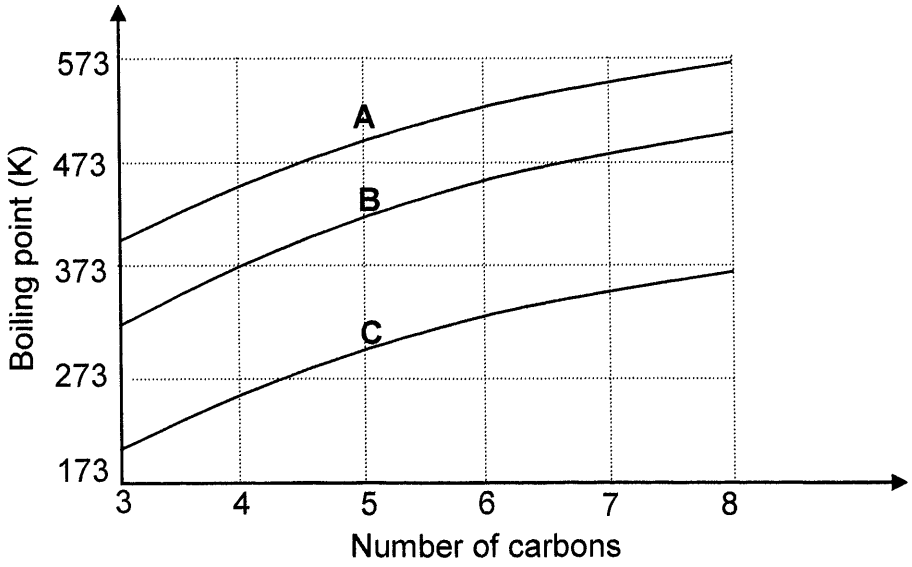

The relationship between boiling point and the number of carbon atoms in straight chain molecules of aldehydes, alkanes and primary alcohols is investigated. Curves **A**, **B** and **C** are obtained.

3.1 Define the term *boiling point*. (2)

3.2 Write down the STRUCTURAL FORMULA of the functional group of the aldehydes. (1)

3.3 The graph shows that the boiling points increase as the number of carbon atoms increases. Fully explain this trend. (3)

3.4 Identify the curve (**A**, **B** or **C**) that represents the following:

3.4.1 Compounds with London forces only (1)

3.4.2 The aldehydes
Explain the answer. (4)

3.5 Use the information in the graph and write down the IUPAC name of the compound with a boiling point of 373 K. (2)

3.6 Write down the IUPAC name of the compound containing five carbon atoms, which has the lowest vapour pressure at a given temperature. (2)
[15]

Downloaded from Stanmorephysics.com

QUESTION 4 (Start on a new page.)

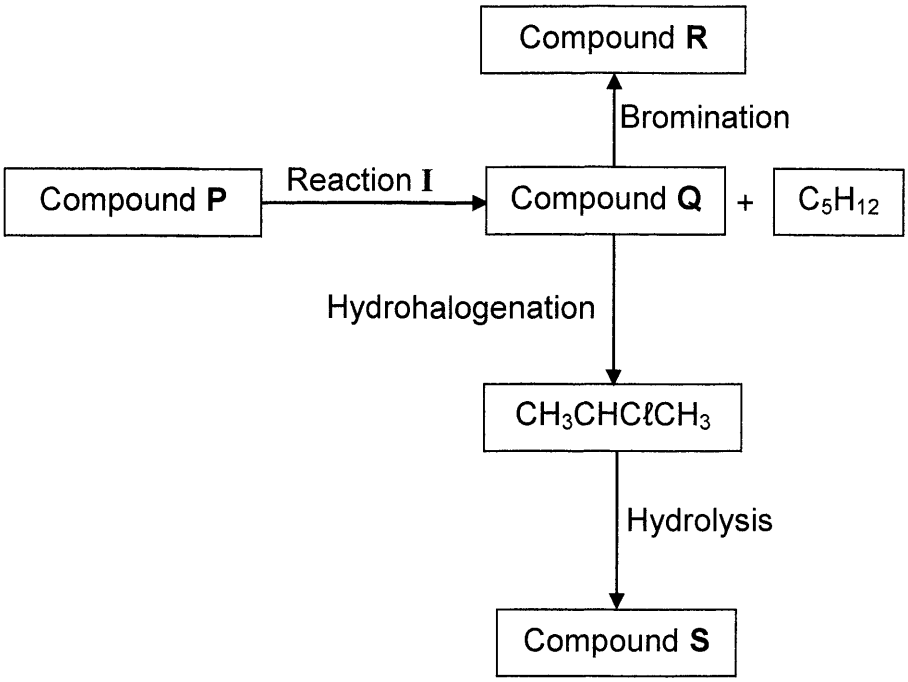

The flow diagram below shows how various organic compounds can be prepared using compound **P** as starting reagent.

4.1 Write down the meaning of the term *hydrohalogenation*. (2)

4.2 Write down the STRUCTURAL FORMULA of compound **Q**. (2)

4.3 **Reaction I** is an elimination reaction.

Write down the:

4.3.1 TYPE of elimination reaction (1)

4.3.2 MOLECULAR FORMULA of compound **P** (1)

4.4 Write down the IUPAC name of compound **R**. (2)

4.5 For the HYDROLYSIS REACTION, write down the:

4.5.1 Balanced equation using structural formulae (5)

4.5.2 TWO reaction conditions (2)
[15]

Downloaded from Stanmorephysics.com

QUESTION 5

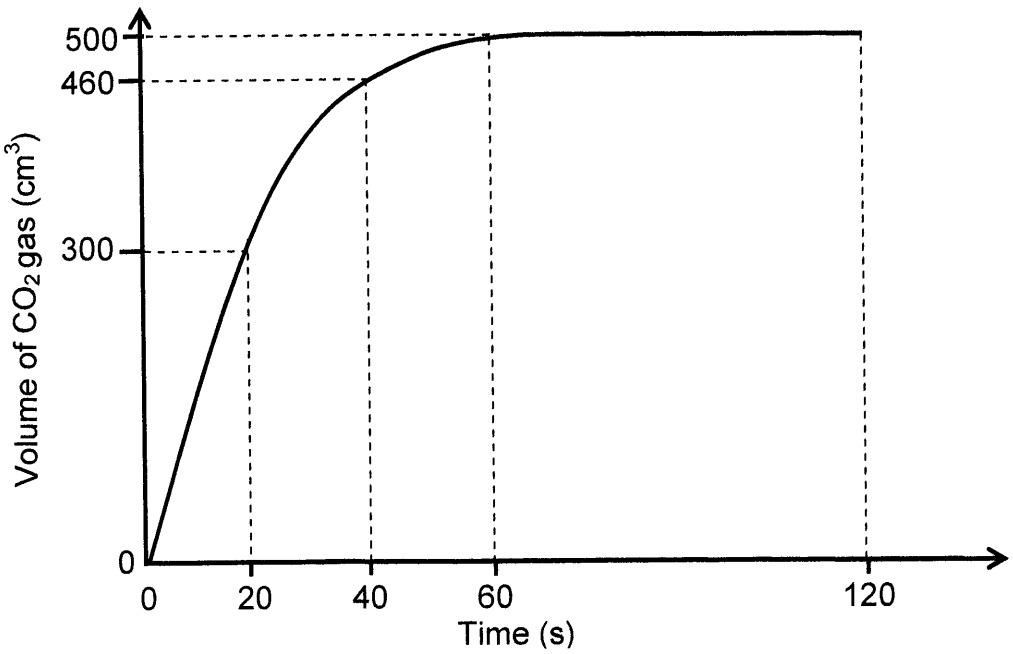

(Start on a new page.)

The reaction of calcium carbonate ($CaCO_3$) and EXCESS dilute hydrochloric acid ($HC\ell$) is used to investigate one of the factors that affects reaction rate. The balanced equation for the reaction is:

$$CaCO_3(s) + 2HC\ell(aq) \rightarrow CaC\ell_2(aq) + H_2O(\ell) + CO_2(g)$$

The same mass of $CaCO_3$ is used in all the experiments and the temperature of the hydrochloric acid in all experiments is 40 °C.

The reaction conditions for each experiment are summarised in the table below.

EXPERIMENT	VOLUME OF $HC\ell(aq)$ (cm^3)	CONCENTRATION OF $HC\ell(aq)$ ($mol{\cdot}dm^{-3}$)	STATE OF DIVISION OF $CaCO_3$
A	500	0,1	granules
B	500	0,1	lumps
C	500	0,1	powder

5.1 For this investigation write down the:

5.1.1 Dependent variable (1)

5.1.2 Independent variable (1)

The carbon dioxide gas, $CO_2(g)$, produced during EXPERIMENT **A**, is collected in a gas syringe. The volume of gas collected is measured every 20 s and the results obtained are shown in the graph below.

KWAZULU-NATAL

Downloaded from Stanmorephysics.com

5.2 What can be deduced from the graph regarding the RATE OF THE REACTION during the time interval:

5.2.1 20 s to 40 s (1)

5.2.2 60 s to 120 s (1)

5.3 Calculate the average rate (in $cm^3 \cdot s^{-1}$) at which $CO_2(g)$ is produced in the experiment. (3)

5.4 How will the volume of $CO_2(g)$ produced in experiment **B** compare to that produced in experiment **A**? Choose from GREATER THAN, SMALLER THAN or EQUAL TO. (1)

5.5 A graph is now drawn for experiment **C** on the same set of axes. How will the gradient of this graph compare to the gradient of the graph for experiment **A**? Choose from GREATER THAN, SMALLER THAN or EQUAL TO.

Use the collision theory to fully explain the answer. (4)

5.6 Assume that the molar gas volume at 40 °C is 25,7 $dm^3 \cdot mol^{-1}$. Calculate the mass of $CaCO_3(s)$ used in experiment **A**. (4)

[16]

Downloaded from Stanmorephysics.com

QUESTION 6 (Start on a new page.)

The dissociation of iodine molecules to iodine atoms (I) is a reversible reaction taking place in a sealed container at 727 °C. The balanced equation for the reaction is:

$$I_2(g) \rightleftharpoons 2I(g)$$

K_c for the reaction at 727 °C is $3,76 \times 10^{-3}$.

6.1 Write down the meaning of the term *reversible reaction.* (1)

6.2 At equilibrium the pressure of the system is increased by decreasing the volume of the container at constant temperature.

How will EACH of the following be affected? Choose from INCREASES, DECREASES or REMAINS THE SAME.

6.2.1 The value of the equilibrium constant (1)

6.2.2 The number of I_2 molecules (1)

6.3 Explain the answer to QUESTION 6.2.2 by referring to Le Chatelier's principle. (2)

6.4 At 227 °C, the K_C value for the reaction above is $5,6 \times 10^{-12}$.

Is the forward reaction ENDOTHERMIC or EXOTHERMIC?
Fully explain the answer. (4)

6.5 A certain mass of iodine molecules (I_2) is sealed in a 12,3 dm^3 flask at a temperature of 727 °C ($K_c = 3,76 \times 10^{-3}$).

When equilibrium is reached, the concentration of the iodine atoms is found to be $4,79 \times 10^{-3}$ $mol \cdot dm^{-3}$. Calculate the INITIAL MASS of the iodine molecules in the flask. (9)
[18]

Downloaded from Stanmorephysics.com

QUESTION 7 (Start on a new page.)

7.1 Ethanoic acid (CH_3COOH) is an ingredient of household vinegar.

7.1.1 Is ethanoic acid a WEAK acid or a STRONG acid? Give a reason for the answer. (2)

7.1.2 An ethanoic acid solution has a pH of 3,85 at 25 °C. Calculate the concentration of the hydronium ions, $H_3O^+(aq)$, in the solution. (3)

Sodium ethanoate, $CH_3COONa(aq)$, forms when ethanoic acid reacts with sodium hydroxide.

7.1.3 Will the pH of a sodium ethanoate solution be GREATER THAN 7, LESS THAN 7 or EQUAL TO 7? (1)

7.1.4 Explain the answer to QUESTION 7.1.3 with the aid of a balanced chemical equation. (3)

7.2 Household vinegar contains 4,52% ethanoic acid, CH_3COOH by volume.

A 1,2 g impure sample of calcium carbonate ($CaCO_3$) is added to 25 cm^3 household vinegar.

On completion of the reaction, the EXCESS ethanoic acid in the household vinegar is neutralised by 14,5 cm^3 of a sodium hydroxide solution of concentration 1 $mol{\cdot}dm^{-3}$. The balanced equation for the reaction is:

$$CH_3COOH(aq) + NaOH(aq) \rightarrow CH_3COONa(aq) + H_2O(\ell)$$

7.2.1 Calculate the number of moles of the unreacted ethanoic acid. (3)

7.2.2 Calcium carbonate reacts with ethanoic acid according to the following balanced equation:

$$CaCO_3(s) + 2CH_3COOH(aq) \rightarrow (CH_3COO)_2Ca(aq) + H_2O + CO_2(g)$$

Calculate the percentage calcium carbonate in the impure sample if 1 cm^3 of household vinegar has a mass of 1 g. (8)

[20]

Downloaded from Stanmorephysics.com

QUESTION 8 (Start on a new page.)

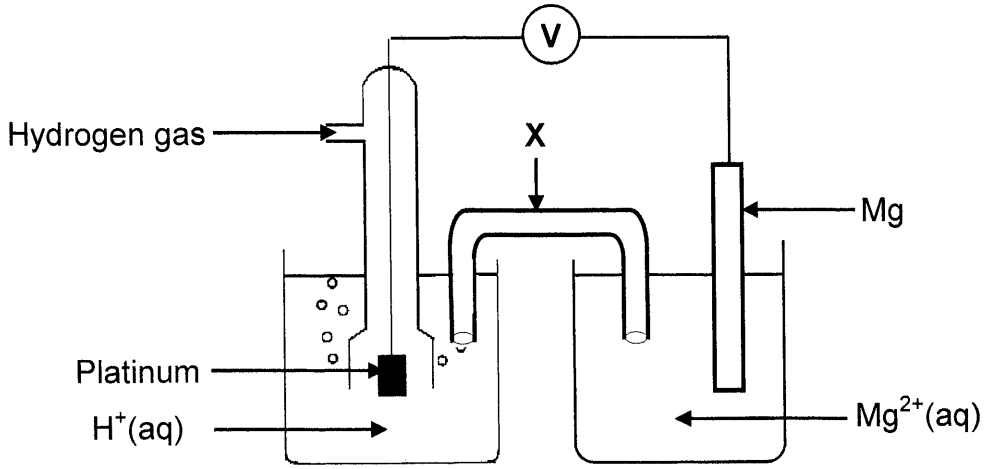

The electrochemical cell illustrated below is set up under standard conditions.

8.1 Component **X** completes the circuit in the cell. State ONE other function of component **X**. (1)

8.2 Define the term *anode*. (2)

8.3 Identify the anode in the cell above. (1)

8.4 Write down the:

8.4.1 Reduction half-reaction that takes place in this cell (2)

8.4.2 NAME or FORMULA of the reducing agent in this cell (1)

8.5 Calculate the initial voltmeter reading of this cell under standard conditions. (4)

8.6 The $Mg|Mg^{2+}$ half-cell is now replaced by a $Cu|Cu^{2+}$ half-cell. It is found that the direction of electron flow changes.

Fully explain why there is a change in direction of electron flow by referring to the relative strengths of the reducing agents involved. (3)
[14]

Downloaded from Stanmorephysics.com

QUESTION 9 (Start on a new page.)

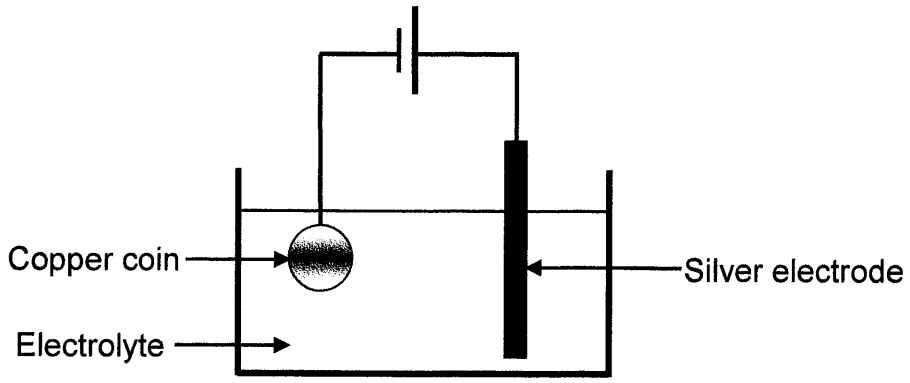

The simplified diagram below represents an electrolytic cell used to electroplate a copper (Cu) coin with silver (Ag).

9.1 Define the term *electrolysis*. (2)

9.2 Which component in the diagram indicates that this is an electrolytic cell? (1)

9.3 Write down the NAME or FORMULA of the electrolyte. (1)

9.4 How will the concentration of the electrolyte change during electroplating? Choose from INCREASES, DECREASES or REMAINS THE SAME.

Give a reason for the answer. (2)

9.5 Write down the balanced equation of the half-reaction that takes place at the silver electrode. (2)
[8]

Downloaded from Stanmorephysics.com

QUESTION 10 (Start on a new page.)

10.

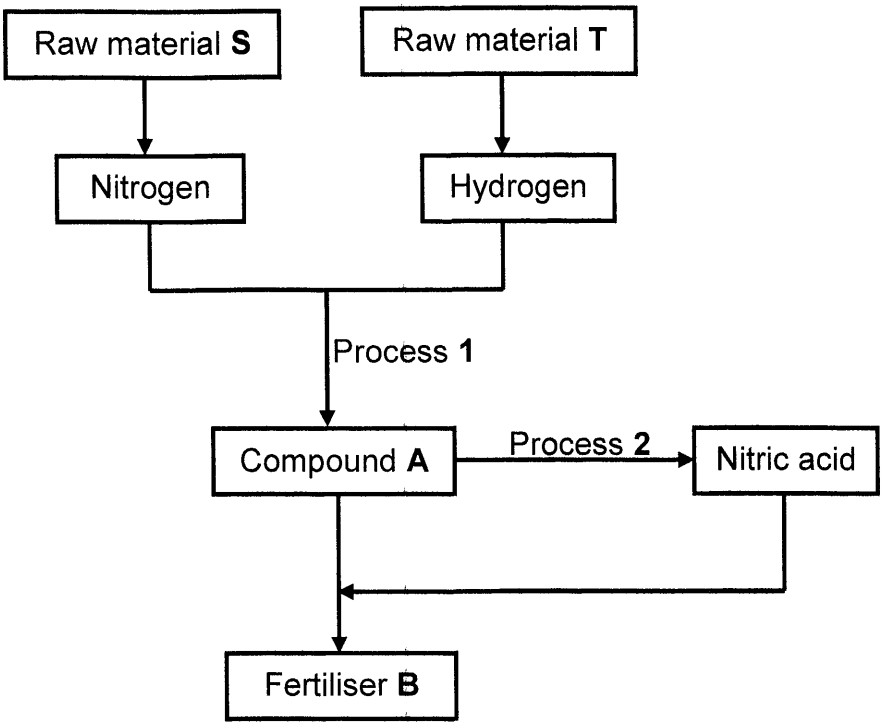

1 The flow diagram below shows how fertiliser **B** is produced in industry.

Write down the:

10.1.1 NAME of **S** (1)

10.1.2 NAME of **T** (1)

10.1.3 NAME or FORMULA of the catalyst used in process **1** (1)

10.1.4 NAME or FORMULA of compound **A** (1)

10.1.5 NAME of process **2** (1)

10.1.6 Balanced equation for the formation of fertiliser **B** (3)

10.2 A 20 kg bag of fertiliser is labelled as follows: **2 : 4 : 3 (X)**.

10.2.1 What does the ratio on the label represent? (1)

10.2.2 The bag contains 2,315 kg phosphorous.

Calculate the value of **X**. (3)
[12]

TOTAL: 150

Copyright reserved

Downloaded from Stanmorephysics.com

DATA FOR PHYSICAL SCIENCES GRADE 12
PAPER 2 (CHEMISTRY)

GEGEWENS VIR FISIESE WETENSKAPPE GRAAD 12
VRAESTEL 2 (CHEMIE)

TABLE 1: PHYSICAL CONSTANTS/*TABEL 1: FISIESE KONSTANTES*

NAME/*NAAM*	SYMBOL/*SIMBOOL*	VALUE/*WAARDE*
Standard pressure *Standaarddruk*	p^{θ}	$1,013 \times 10^{5}$ Pa
Molar gas volume at STP *Molêre gasvolume by STD*	V_m	$22,4\ dm^{3}\cdot mol^{-1}$
Standard temperature *Standaardtemperatuur*	T^{θ}	273 K
Charge on electron *Lading op elektron*	e	$-1,6 \times 10^{-19}$ C
Avogadro's constant *Avogadro-konstante*	N_A	$6,02 \times 10^{23}\ mol^{-1}$

TABLE 2: FORMULAE/*TABEL 2: FORMULES*

$n = \frac{m}{M}$	$n = \frac{N}{N_A}$
$c = \frac{n}{V}$ or/*of* $c = \frac{m}{MV}$	$n = \frac{V}{V_m}$
$\frac{c_a V_a}{c_b V_b} = \frac{n_a}{n_b}$	$pH = -\log[H_3O^+]$
$K_w = [H_3O^+][OH^-] = 1 \times 10^{-14}$ at/*by* 298 K	
$E^{\theta}_{cell} = E^{\theta}_{cathode} - E^{\theta}_{anode} / E^{\theta}_{sel} = E^{\theta}_{katode} - E^{\theta}_{anode}$ or/*of* $E^{\theta}_{cell} = E^{\theta}_{reduction} - E^{\theta}_{oxidation} / E^{\theta}_{sel} = E^{\theta}_{reduksie} - E^{\theta}_{oksidasie}$ or/*of* $E^{\theta}_{cell} = E^{\theta}_{oxidising\ agent} - E^{\theta}_{reducing\ agent} / E^{\theta}_{sel} = E^{\theta}_{oksideermiddel} - E^{\theta}_{reduseermiddel}$	

TABLE 3: THE PERIODIC TABLE OF ELEMENTS
TABEL 3: DIE PERIODIEKE TABEL VAN ELEMENTE

KEY/*SLEUTEL*

Atomic number / *Atoomgetal*

Electronegativity / *Elektronegatiwiteit* — 29 | 1,9 | Cu | 63,5 — Symbol / *Simbool*

Approximate relative atomic mass / *Benaderde relatiewe atoommassa*

1 (I)	2 (II)	3	4	5	6	7	8	9	10	11	12	13 (III)	14 (IV)	15 (V)	16 (VI)	17 (VII)	18 (VIII)
1 H 2,1 1																	2 He 4
3 Li 1,0 7	4 Be 1,5 9											5 B 2,0 11	6 C 2,5 12	7 N 3,0 14	8 O 3,5 16	9 F 4,0 19	10 Ne 20
11 Na 0,9 23	12 Mg 1,2 24											13 Aℓ 1,5 27	14 Si 1,8 28	15 P 2,1 31	16 S 2,5 32	17 Cℓ 3,0 35,5	18 Ar 40
19 K 0,8 39	20 Ca 1,0 40	21 Sc 1,3 45	22 Ti 1,5 48	23 V 1,6 51	24 Cr 1,6 52	25 Mn 1,5 55	26 Fe 1,8 56	27 Co 1,8 59	28 Ni 1,8 59	29 Cu 1,9 63,5	30 Zn 1,6 65	31 Ga 1,6 70	32 Ge 1,8 73	33 As 2,0 75	34 Se 2,4 79	35 Br 2,8 80	36 Kr 84
37 Rb 0,8 86	38 Sr 1,0 88	39 Y 1,2 89	40 Zr 1,4 91	41 Nb 92	42 Mo 1,8 96	43 Tc 1,9	44 Ru 2,2 101	45 Rh 2,2 103	46 Pd 2,2 106	47 Ag 1,9 108	48 Cd 1,7 112	49 In 1,7 115	50 Sn 1,8 119	51 Sb 1,9 122	52 Te 2,1 128	53 I 2,5 127	54 Xe 131
55 Cs 0,7 133	56 Ba 0,9 137	57 La 139	72 Hf 1,6 179	73 Ta 181	74 W 184	75 Re 186	76 Os 190	77 Ir 192	78 Pt 195	79 Au 197	80 Hg 201	81 Tℓ 1,8 204	82 Pb 1,8 207	83 Bi 1,9 209	84 Po 2,0	85 At 2,5	86 Rn
87 Fr 0,7	88 Ra 0,9 226	89 Ac															

58 Ce 140	59 Pr 141	60 Nd 144	61 Pm	62 Sm 150	63 Eu 152	64 Gd 157	65 Tb 159	66 Dy 163	67 Ho 165	68 Er 167	69 Tm 169	70 Yb 173	71 Lu 175
90 Th 232	91 Pa	92 U 238	93 Np	94 Pu	95 Am	96 Cm	97 Bk	98 Cf	99 Es	100 Fm	101 Md	102 No	103 Lr

Downloaded from Stanmorephysics.com

Downloaded from Stanmorephysics.com

TABLE 4A: STANDARD REDUCTION POTENTIALS
TABEL 4A: STANDAARD-REDUKSIEPOTENSIALE

Increasing oxidising ability/*Toenemende oksiderende vermoë* (↑)

Increasing reducing ability/*Toenemende reduserende vermoë* (↓)

Half-reactions/*Halfreaksies*			E^{θ} (V)
$F_2(g) + 2e^-$	⇌	$2F^-$	+ 2,87
$Co^{3+} + e^-$	⇌	Co^{2+}	+ 1,81
$H_2O_2 + 2H^+ + 2e^-$	⇌	$2H_2O$	+1,77
$MnO_4^- + 8H^+ + 5e^-$	⇌	$Mn^{2+} + 4H_2O$	+ 1,51
$C\ell_2(g) + 2e^-$	⇌	$2C\ell^-$	+ 1,36
$Cr_2O_7^{2-} + 14H^+ + 6e^-$	⇌	$2Cr^{3+} + 7H_2O$	+ 1,33
$O_2(g) + 4H^+ + 4e^-$	⇌	$2H_2O$	+ 1,23
$MnO_2 + 4H^+ + 2e^-$	⇌	$Mn^{2+} + 2H_2O$	+ 1,23
$Pt^{2+} + 2e^-$	⇌	Pt	+ 1,20
$Br_2(\ell) + 2e^-$	⇌	$2Br^-$	+ 1,07
$NO_3^- + 4H^+ + 3e^-$	⇌	$NO(g) + 2H_2O$	+ 0,96
$Hg^{2+} + 2e^-$	⇌	$Hg(\ell)$	+ 0,85
$Ag^+ + e^-$	⇌	Ag	+ 0,80
$NO_3^- + 2H^+ + e^-$	⇌	$NO_2(g) + H_2O$	+ 0,80
$Fe^{3+} + e^-$	⇌	Fe^{2+}	+ 0,77
$O_2(g) + 2H^+ + 2e^-$	⇌	H_2O_2	+ 0,68
$I_2 + 2e^-$	⇌	$2I^-$	+ 0,54
$Cu^+ + e^-$	⇌	Cu	+ 0,52
$SO_2 + 4H^+ + 4e^-$	⇌	$S + 2H_2O$	+ 0,45
$2H_2O + O_2 + 4e^-$	⇌	$4OH^-$	+ 0,40
$Cu^{2+} + 2e^-$	⇌	Cu	+ 0,34
$SO_4^{2-} + 4H^+ + 2e^-$	⇌	$SO_2(g) + 2H_2O$	+ 0,17
$Cu^{2+} + e^-$	⇌	Cu^+	+ 0,16
$Sn^{4+} + 2e^-$	⇌	Sn^{2+}	+ 0,15
$S + 2H^+ + 2e^-$	⇌	$H_2S(g)$	+ 0,14
$2H^+ + 2e^-$	**⇌**	**$H_2(g)$**	**0,00**
$Fe^{3+} + 3e^-$	⇌	Fe	– 0,06
$Pb^{2+} + 2e^-$	⇌	Pb	– 0,13
$Sn^{2+} + 2e^-$	⇌	Sn	– 0,14
$Ni^{2+} + 2e^-$	⇌	Ni	– 0,27
$Co^{2+} + 2e^-$	⇌	Co	– 0,28
$Cd^{2+} + 2e^-$	⇌	Cd	– 0,40
$Cr^{3+} + e^-$	⇌	Cr^{2+}	– 0,41
$Fe^{2+} + 2e^-$	⇌	Fe	– 0,44
$Cr^{3+} + 3e^-$	⇌	Cr	– 0,74
$Zn^{2+} + 2e^-$	⇌	Zn	– 0,76
$2H_2O + 2e^-$	⇌	$H_2(g) + 2OH^-$	– 0,83
$Cr^{2+} + 2e^-$	⇌	Cr	– 0,91
$Mn^{2+} + 2e^-$	⇌	Mn	– 1,18
$A\ell^{3+} + 3e^-$	⇌	$A\ell$	– 1,66
$Mg^{2+} + 2e^-$	⇌	Mg	– 2,36
$Na^+ + e^-$	⇌	Na	– 2,71
$Ca^{2+} + 2e^-$	⇌	Ca	– 2,87
$Sr^{2+} + 2e^-$	⇌	Sr	– 2,89
$Ba^{2+} + 2e^-$	⇌	Ba	– 2,90
$Cs^+ + e^-$	⇌	Cs	- 2,92
$K^+ + e^-$	⇌	K	– 2,93
$Li^+ + e^-$	⇌	Li	– 3,05

Downloaded from Stanmorephysics.com

TABLE 4B: STANDARD REDUCTION POTENTIALS
TABEL 4B: STANDAARD-REDUKSIEPOTENSIALE

Increasing oxidising ability/*Toenemende oksiderende vermoë* (↓)

Increasing reducing ability/*Toenemende reduserende vermoë* (↑)

Half-reactions/*Halfreaksies*			E^{θ} (V)
$Li^+ + e^-$	⇌	Li	– 3,05
$K^+ + e^-$	⇌	K	– 2,93
$Cs^+ + e^-$	⇌	Cs	– 2,92
$Ba^{2+} + 2e^-$	⇌	Ba	– 2,90
$Sr^{2+} + 2e^-$	⇌	Sr	– 2,89
$Ca^{2+} + 2e^-$	⇌	Ca	– 2,87
$Na^+ + e^-$	⇌	Na	– 2,71
$Mg^{2+} + 2e^-$	⇌	Mg	– 2,36
$A\ell^{3+} + 3e^-$	⇌	$A\ell$	– 1,66
$Mn^{2+} + 2e^-$	⇌	Mn	– 1,18
$Cr^{2+} + 2e^-$	⇌	Cr	– 0,91
$2H_2O + 2e^-$	⇌	$H_2(g) + 2OH^-$	– 0,83
$Zn^{2+} + 2e^-$	⇌	Zn	– 0,76
$Cr^{3+} + 3e^-$	⇌	Cr	– 0,74
$Fe^{2+} + 2e^-$	⇌	Fe	– 0,44
$Cr^{3+} + e^-$	⇌	Cr^{2+}	– 0,41
$Cd^{2+} + 2e^-$	⇌	Cd	– 0,40
$Co^{2+} + 2e^-$	⇌	Co	– 0,28
$Ni^{2+} + 2e^-$	⇌	Ni	– 0,27
$Sn^{2+} + 2e^-$	⇌	Sn	– 0,14
$Pb^{2+} + 2e^-$	⇌	Pb	– 0,13
$Fe^{3+} + 3e^-$	⇌	Fe	– 0,06
$2H^+ + 2e^-$	**⇌**	**$H_2(g)$**	**0,00**
$S + 2H^+ + 2e^-$	⇌	$H_2S(g)$	+ 0,14
$Sn^{4+} + 2e^-$	⇌	Sn^{2+}	+ 0,15
$Cu^{2+} + e^-$	⇌	Cu^+	+ 0,16
$SO_4^{2-} + 4H^+ + 2e^-$	⇌	$SO_2(g) + 2H_2O$	+ 0,17
$Cu^{2+} + 2e^-$	⇌	Cu	+ 0,34
$2H_2O + O_2 + 4e^-$	⇌	$4OH^-$	+ 0,40
$SO_2 + 4H^+ + 4e^-$	⇌	$S + 2H_2O$	+ 0,45
$Cu^+ + e^-$	⇌	Cu	+ 0,52
$I_2 + 2e^-$	⇌	$2I^-$	+ 0,54
$O_2(g) + 2H^+ + 2e^-$	⇌	H_2O_2	+ 0,68
$Fe^{3+} + e^-$	⇌	Fe^{2+}	+ 0,77
$NO_3^- + 2H^+ + e^-$	⇌	$NO_2(g) + H_2O$	+ 0,80
$Ag^+ + e^-$	⇌	Ag	+ 0,80
$Hg^{2+} + 2e^-$	⇌	$Hg(\ell)$	+ 0,85
$NO_3^- + 4H^+ + 3e^-$	⇌	$NO(g) + 2H_2O$	+ 0,96
$Br_2(\ell) + 2e^-$	⇌	$2Br^-$	+ 1,07
$Pt^{2+} + 2e^-$	⇌	Pt	+ 1,20
$MnO_2 + 4H^+ + 2e^-$	⇌	$Mn^{2+} + 2H_2O$	+ 1,23
$O_2(g) + 4H^+ + 4e^-$	⇌	$2H_2O$	+ 1,23
$Cr_2O_7^{2-} + 14H^+ + 6e^-$	⇌	$2Cr^{3+} + 7H_2O$	+ 1,33
$C\ell_2(g) + 2e^-$	⇌	$2C\ell^-$	+ 1,36
$MnO_4^- + 8H^+ + 5e^-$	⇌	$Mn^{2+} + 4H_2O$	+ 1,51
$H_2O_2 + 2H^+ + 2e^-$	⇌	$2H_2O$	+1,77
$Co^{3+} + e^-$	⇌	Co^{2+}	+ 1,81
$F_2(g) + 2e^-$	⇌	$2F^-$	+ 2,87

Copyright reserved

Downloaded from Stanmorephysics.com

EA520EF2K0036005